INTERNATIONAL INDIAN SCHOOL BURAIDAH

Worksheet for the Academic Year 2023-24

MATHEMATICS WORKSHEET-08

Ch#9 Addition and Subtraction up to 99

Name: _____ Class 1 ( ) Date:

I. Add the following:

	T	O
	7	2
+		3

	T	O
	1	5
+	2	0

	T	O
☐	2	7
+	1	5

	T	O
☐	6	8
+		3

	T	O
☐	3	8
+	1	2

	T	O
	8	2
+	1	7

II. Subtract the following:-

	T	O
	5	7
–		3

	T	O
	1	5
–		5

	T	O
	6	8
–	4	0

	T	O
	4	4
–	1	8

	T	O
	8	2
−	1	5

	T	O
	1	3
−		7

III. Story sums

1. **Riya has 12 blue pencils and 5 red pencils. How many pencils does she have now?**

	T	O
□		

Riya has _____ pencils.

2. **There are 39 frogs in a pond. 12 hopped away. How many frogs are left in the pond?**

	T	O
□		

There are ____ frogs left.