INTERNATIONAL INDIAN SCHOOL BURAIDAH

WORKSHEET FOR THE ACADEMIC YEAR 2024-25

MATHEMATICS WORKSHEET-06

Ch#6 Adding Greater Numbers

Name: _____ Class 1 ( ) Date: _____

I. Fill in the blanks.

a) 71 + 0 = _____
b) 0 + 21 = _____
c) 1 + 45 = _____
d) 88 + 1 = _____
e) 10 + 32 = _____
f) 76 + 10 = _____

II. Count forward to add. Start with bigger number.

a) 3 4
+ 3
_____

b) 7 9
+ 2
_____
_____

c) 8 5
+ 5
_____
_____

d) 1
+ 2 8
_____
_____

e) 3
+7 8
_____
_____

III. Use the number line to add.

56	57	58	59	60	61	62	63	64	65	66	67	68	69	70	71

a) 5 9
+ 5
☐

b) 6 0
+ 5
☐

c) 5 6
+ 7
☐

d) 6 8
+ 3
☐

IV. Add the following:

+

T	O
7	2
	3

+

T	O
1	5
2	0

+

T	O
2	7
4	2

+

T	O
6	5
	3

	T	O
	3	7
+	1	2

	T	O
	8	2
+	1	7

V. Solve the following.

	T	O
	5	7
+	1	0

	T	O
	1	5
+	6	2

	T	O
	2	8
+	4	0

	T	O
	4	2
+	1	7

VI. Story sums.

1. **Tom has 12 yellow pencils and 25 red pencils. How many pencils does he have in total?**

	T	O

Tom has _____ pencils in all.

2. **On the road 40 cars and 34 scooters. How many vehicles are there in all?**

	T	O

There are ____ vehicles in all.