INTERNATIONAL INDIAN SCHOOL BURAIDAH

WORKSHEET FOR THE ACADEMIC YEAR 2024-25

MATHEMATICS WORKSHEET-08

Ch#7 Subtracting Greater Numbers

Name: _____ Class 1 ( ) Date: _____

A. Fill in the blanks.

a) 24 - 0 = _____
b) 76 - 76 = _____
c) 51 - 1 = _____
d) 88 - 10 = _____
e) 90 - 10 = _____
f) 32 - ____ = 31
g) One less than 98 is _____
h) Number before 40 is _____

B. Use addition facts to subtract.

8+3 =11

9 + 7 = 16

11 – 8 = _____

11 – 3 = _____

16 – 9 = _____

16 - 7 = _____

C. Use the number line to subtract.

76	77	78	79	80	81	82	83	84	85	86	87	88	89	90	91

a) 8 9
- 6
[ ]

b) 8 0
- 4
[ ]

c) 8 6
- 5
[ ]

d) 9 1
- 3
[ ]

D. Subtract the following:

	T	O
	6	9
-		3

	T	O
	7	5
-	2	0

	T	O
	4	7
-	4	2

	T	O
	6	5
-	1	0

E. Solve the following.

	T	O
	9	0
-	1	0

	T	O
	6	5
-	6	0

	T	O
	5	8
-	3	6

	T	O
	7	7
-	1	7

F. Story sums.

1. **There are 35 students in Class 1. 15 of them are boys. How many girls are in Class 1?**

	T	O
☐		

Ans: There are _____ girls in Class 1.

2. **I had 84 marbles. I gave 12 of them to Peter. How many marbles are left with me now?**

	T	O
☐		

Ans: There are ____ marbles left with me.