INTERNATIONAL INDIAN SCHOOL BURAIDAH

Worksheet for the Academic Year 2024- 25

Name:_____ CLASS:2 ( ) SUBJECT : MATHS / DATE:____

Ch#13 DATA

A.Fill in the blanks:

1.A _____ helps us organise information about important things .

2.Data can be represented by _____, _____ ,_____or _____.

Study the table given below and answer the questions

Car Color	Number of cars
Red Car	16
Green Car	12
Blue Car	5
Black Car	4
Orange Car	13

1. How many red and black cars are there together? ☐

2. How many more orange cars than blue cars are there? ☐

3. How many orange cars are there? ☐

4. How many green and orange cars are there together? ☐

.

C.

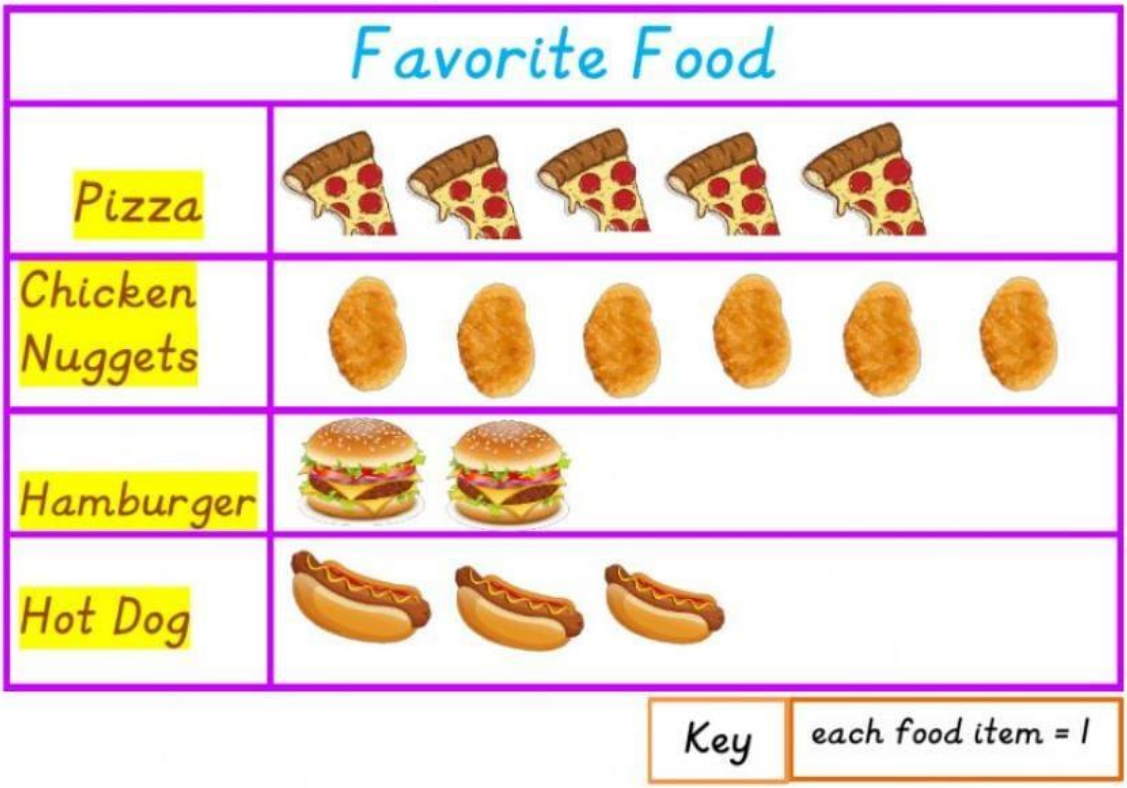

The pictograph shows the students favorite foods. Use the graph to answer the questions.

1. What is the title of the graph? _____

2. How many students like hot dog? _____

3. How many students like pizza? _____

4. Which food item is the favorite? _____

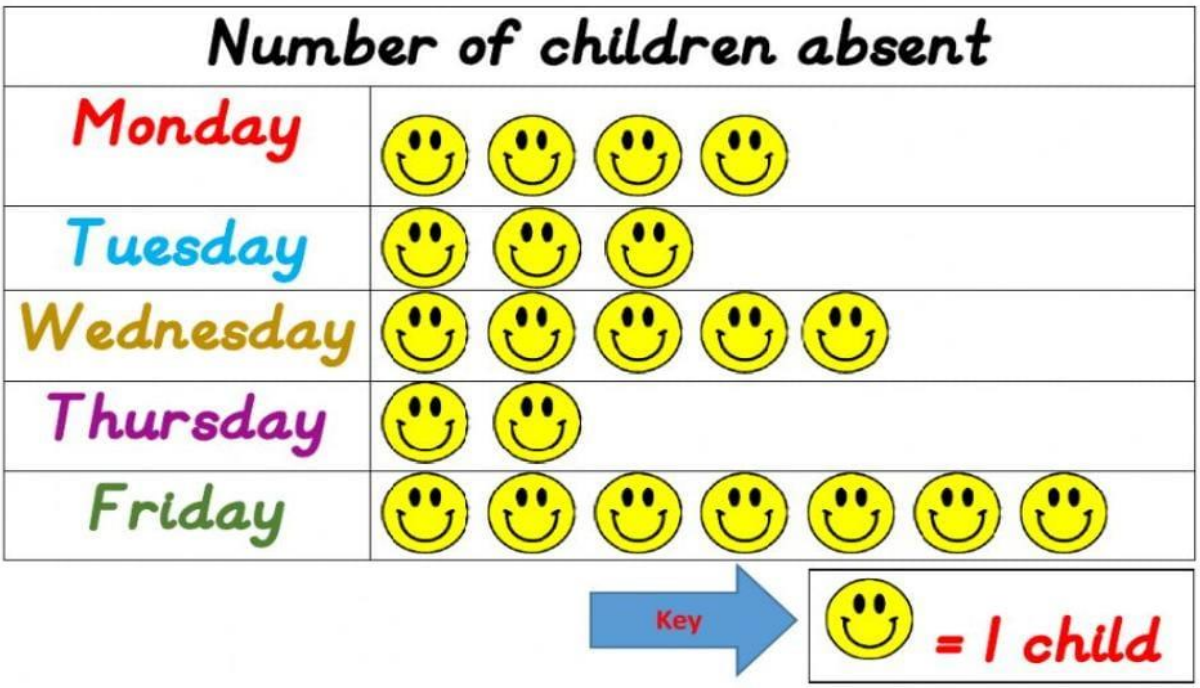

D.Based on the data given below, write the answers:

1. What is the title of the graph?

2. How many children were absent on Monday?

3. Which day three children were absent?

4. Which day only two children were absent?

5. What does 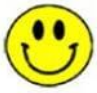 represent?